How many can you see in the box?

Circle the correct answer

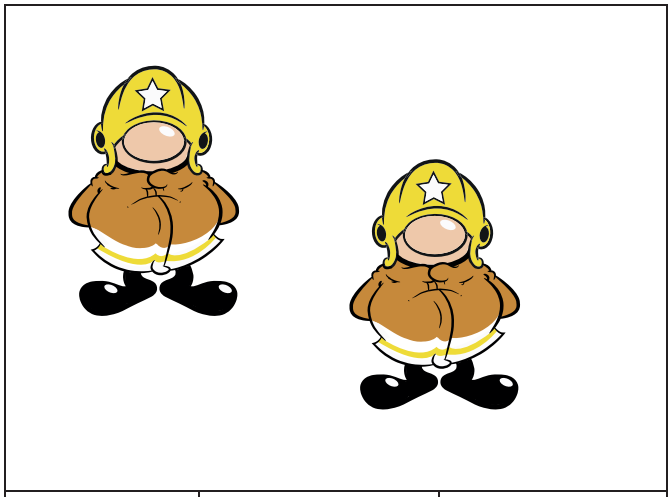

1	2	3

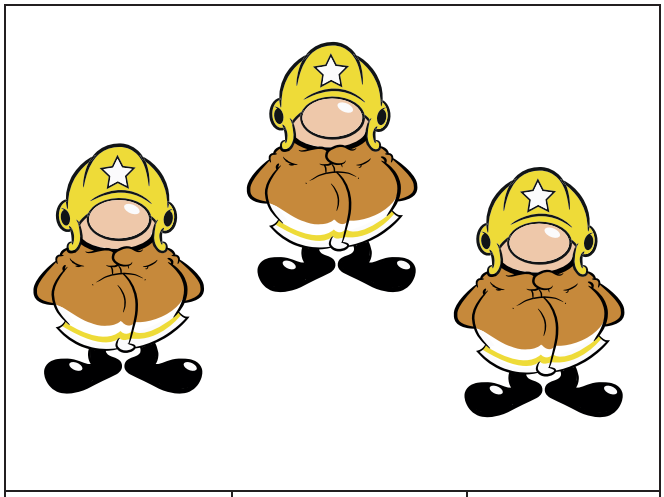

4	2	3

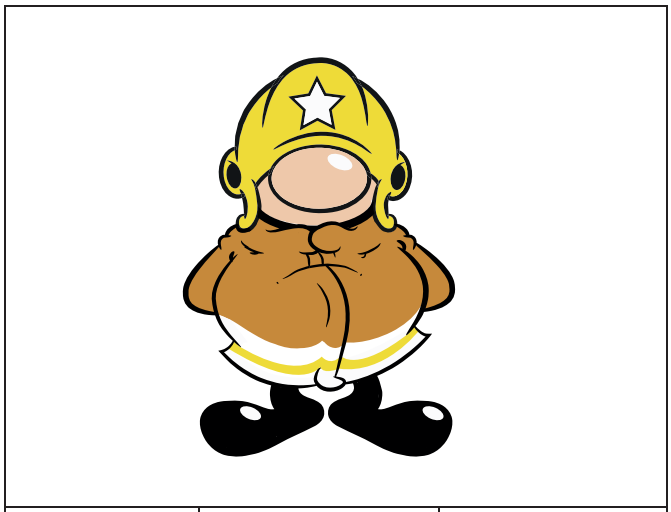

2	1	3

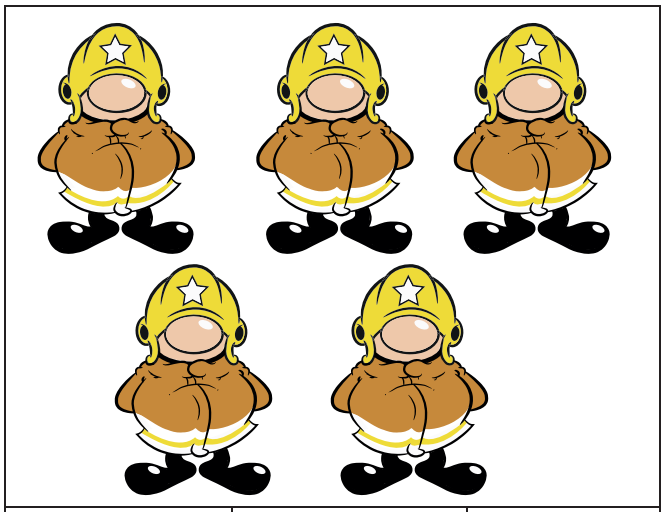

5	3	4

Bonus question

How many firefighters are there all together?

West Yorkshire Fire & Rescue Service

How many can you see in the box?

Circle the correct answer

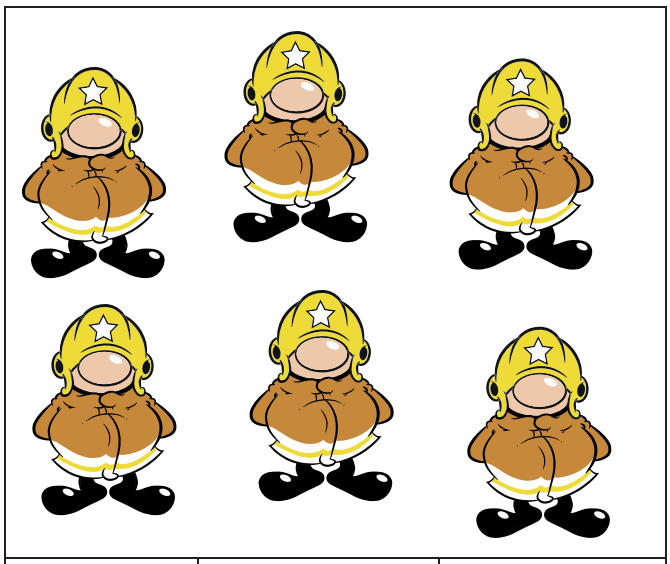

3	5	6

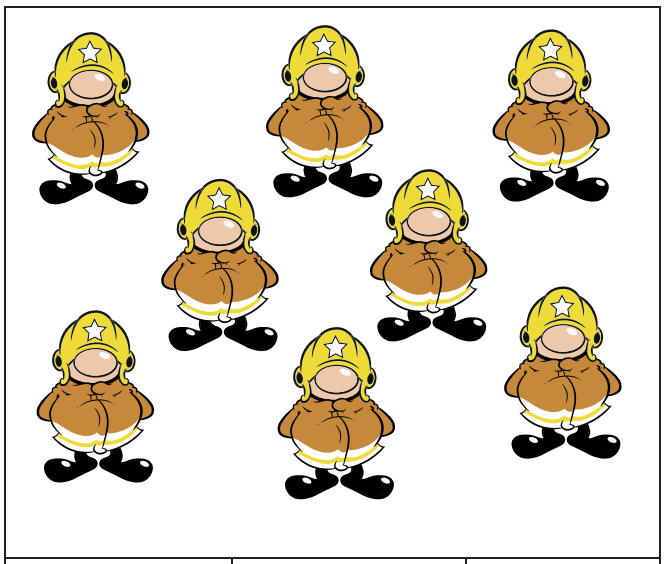

7	8	6

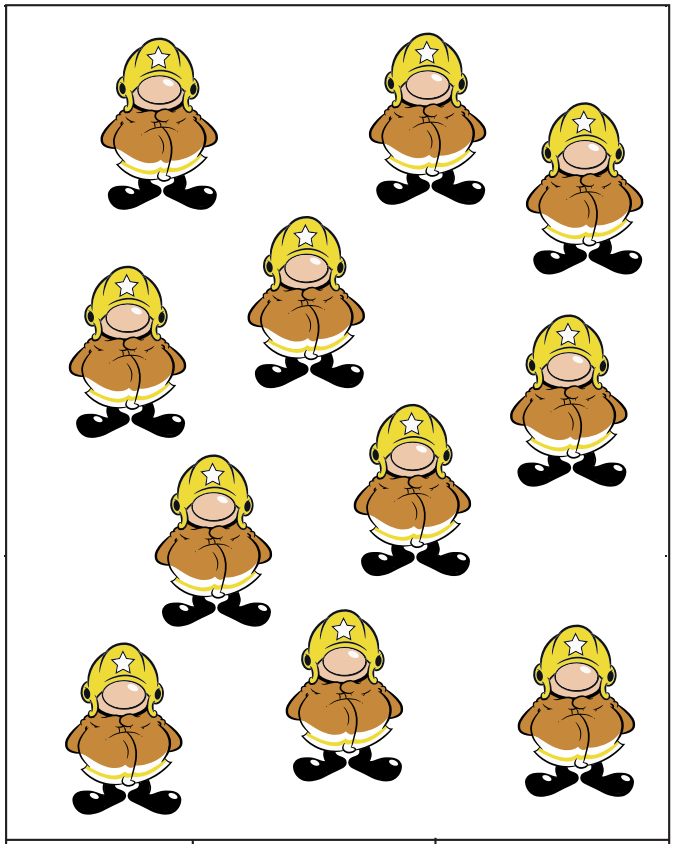

10	11	12

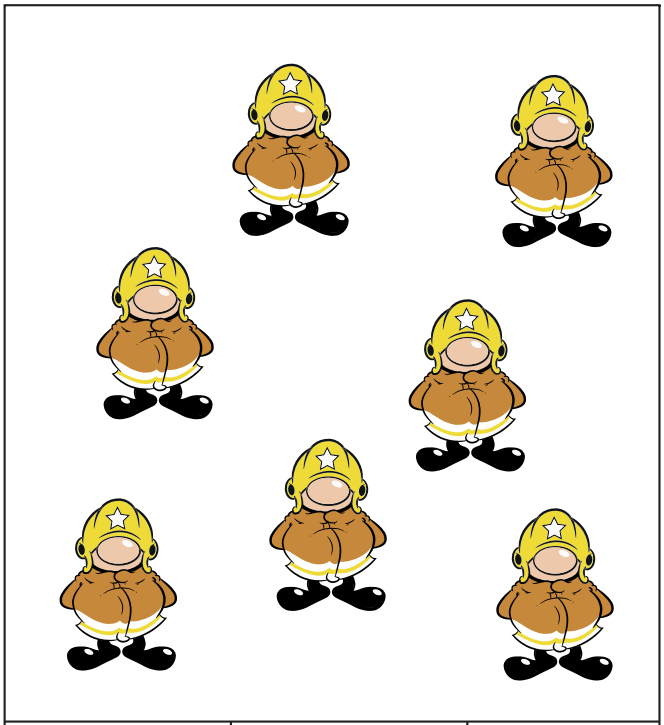

5	6	7

West Yorkshire
Fire & Rescue Service